Name:_____Date:_____Class Period:____

Medieval Architectural Styles Worksheet

Identify which Medieval architectural style was used in the design of the following buildings (Byzantine, Romanesque, or Gothic):

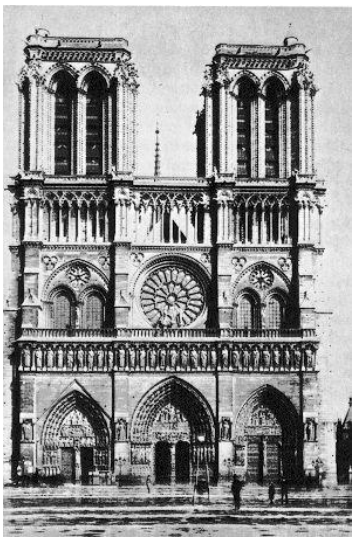

1. _____

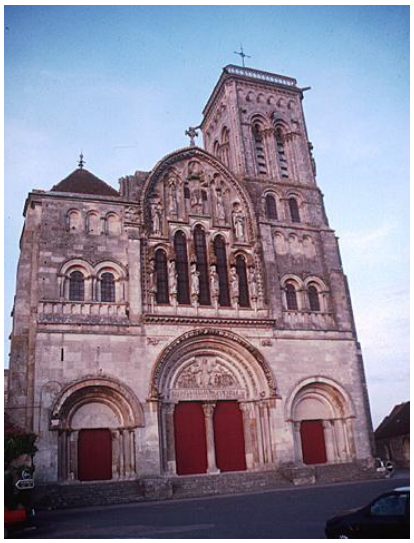

2._____

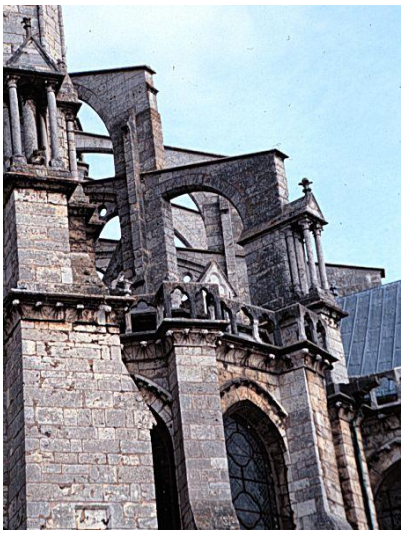

3. _____

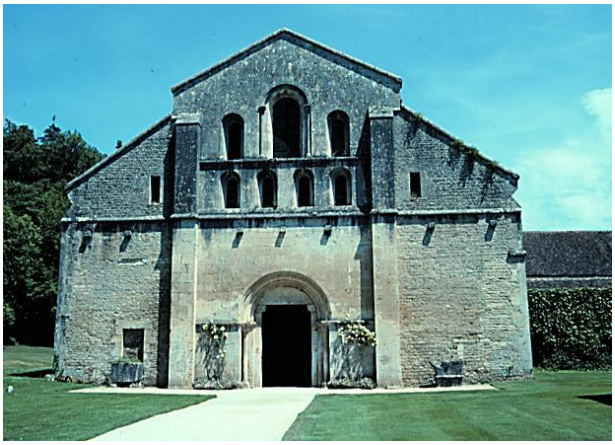

4. _____

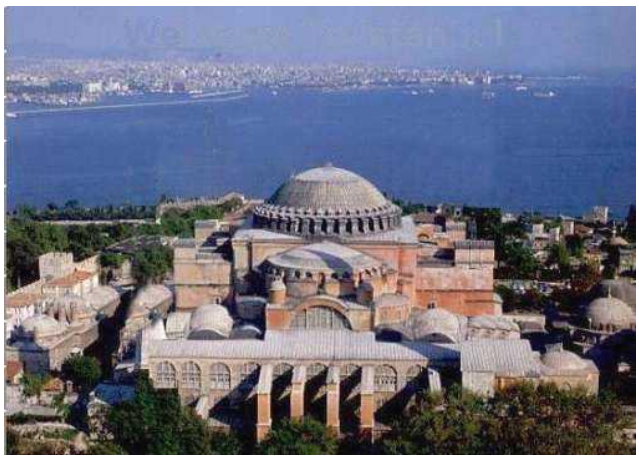

5._____

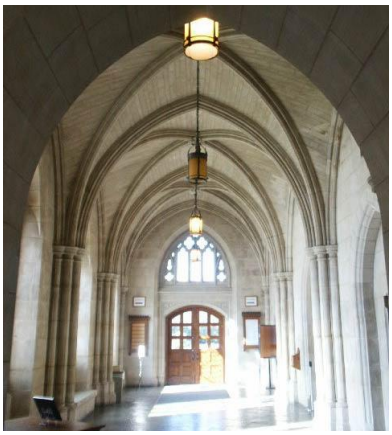

6._____

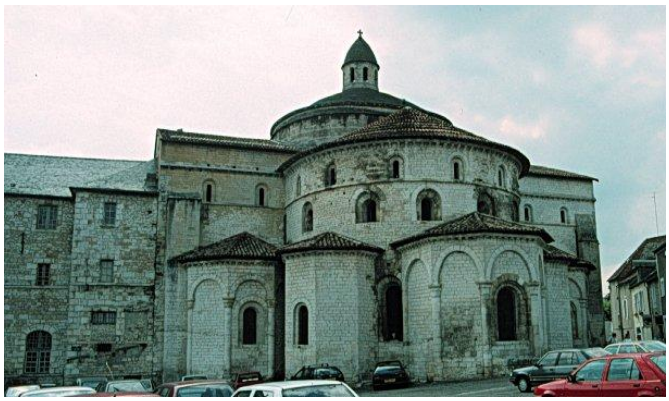

7._____

Create PDF with GO2PDF for free, if you wish to remove this line, click here to buy Virtual PDF Printer

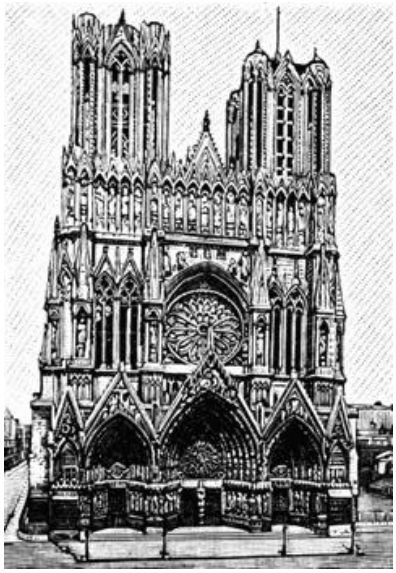

8._____

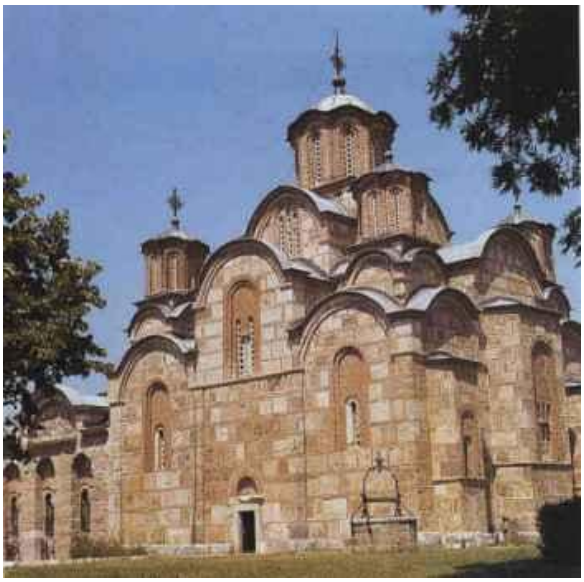

9._____

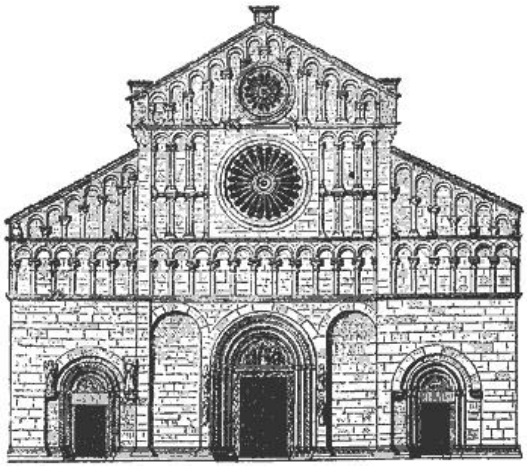

10._____

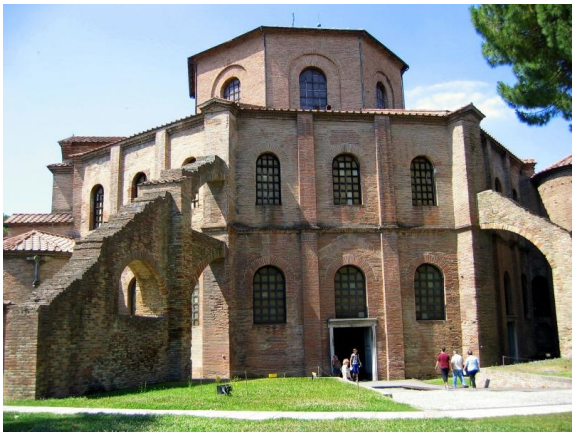

11._____

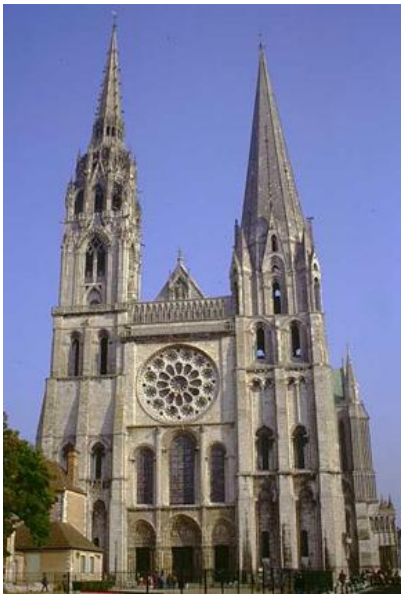

12._____

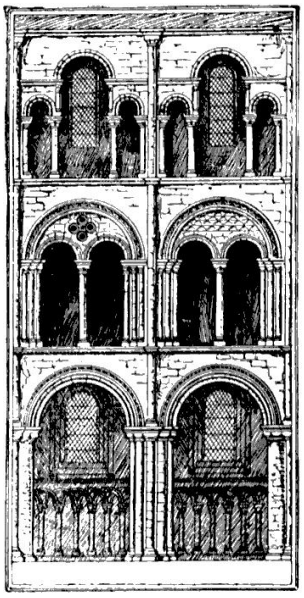

13._____

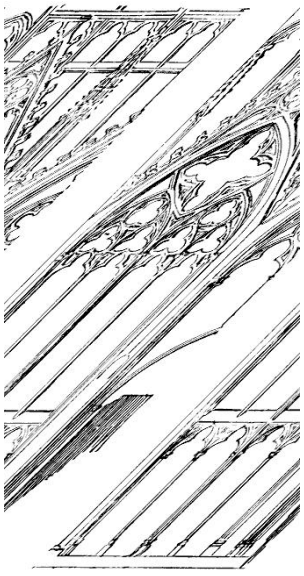

14._____

Create PDF with GO2PDF for free, if you wish to remove this line, click here to buy Virtual PDF Printer

Answer Key:

1. Gothic
2. Romanesque
3. Gothic
4. Romanesque
5. Byzantine
6. Gothic
7. Romanesque
8. Gothic
9. Byzantine
10. Romanesque
11. Byzantine
12. Gothic
13. Romanesque
14. Byzantine

Create PDF with GO2PDF for free, if you wish to remove this line, click here to buy Virtual PDF Printer